SNAP 2009

PREVIOUS SNAP QUESTION PAPER

Section I

1. A dice is rolled three times and sum of three numbers appearing on the uppermost face is 15. The chance that the first roll was a four is

(1) 2/5 (2) 1/5
(3) 1/6 (4) None of these

2. A boat covers a distance of 30 kms downstream in 2 hours while it takes 6 hours to cover the same distance upstream. What is the speed of the boat in kms per hour?

(1) 5 (2) 7.5
(3) 13 (4) 18

3. A five digit number is formed by using the digits 1, 2, 3, 4 and 5 without repetitions. What is the probability that the number is divisible by 4?

(1) 1/5 (2) 5/6
(3) 4/5 (4) None of these

4. If the algebraic sum of deviations of 20 observations measured from 23 is 70, mean of these observations would be

(1) 24 (2) 25
(3) 26 (4) None of these

5. An alloy of gold and silver weighs 50 gms. It contains 80% gold. How much gold should be added to the alloy so that percentage of gold is increased to 90?

(1) 50 gms (2) 60 gms
(3) 30 gms (4) 40 gms

6. Weekly incomes of two persons are in the ratio of 7 : 3 and their weekly expenses are in the ratio of 5 : 2. If each of them saves Rs. 300 per week, then the weekly income of the first person is

(1) Rs. 7500 (2) Rs. 4500
(3) Rs. 6300 (4) Rs. 5400

7. Wheat is now being sold at Rs. 27 per kg. During last month its cost was Rs. 24 per kg. Find by how much per cent a family reduces its consumption so as to keep the expenditure fixed.

(1) 10.2% (2) 12.1%
(3) 12.3% (4) 11.1%

8. There are 10 stations on a railway line. The number of different journey tickets that are required by the authorities is

(1) 92 (2) 90
(3) 91 (4) None of these

9. The radius of circle is so increased that its circumference increased by 5%. The area of the circle then increases by

(1) 12.5% (2) 10.25%
(3) 10.5% (4) 11.25%

10. In how many ways can the letters of the word ABACUS be rearranged such that the vowels always appear together?

(1) 6!/2! (2) 3!*3!
(3) (3!*3!)/2! (4) (4!*3!)/2!

11. In 4 years, Rs. 6000 amounts to Rs. 8000. In what time at the same rate will Rs. 525 amount to Rs. 700?

(1) 2 years (2) 3 years
(3) 4 years (4) 5 years

Instructions for questions 12 - 14:
At the start of a game of cards, J and B together had four times as much money as T, while T and B together had three times as much as J.
At the end of the evening, J and B together had three times as much money as T, while T and B together had twice as much as J. B lost Rs. 200

12. What fraction of the total money did T have at the beginning of the game?

(1) 1/3 (2) 1/8
(3) 2/9 (4) 1/5

13. What fraction of the total money did J win/lose?

(1) Won 1/12 (2) Lost 1/6
(3) Lost 1/3 (4) Won 1/5

14. What amount did B start with?

(1) Rs. 575 (2) Rs. 375
(3) Rs. 825 (4) Rs. 275

15. If a and b are negative, and c is positive, which of the following statement/s is/are true?

I) $a - b < a - c$ II) if $a < b$, then $a/c < b/c$
III) $a/b < a/c$

(1) I only (2) II only
(3) III only (4) II and III only

16. The diagonal of a square is $4\sqrt{\ }$ cm. The diagonal of another square whose area is double that of the first square is

(1) 8 cm (2) $8\sqrt{\ }$ cm
(3) $4\sqrt{\ }$ cm (4) 16 cm

17. The maximum length of a pencil that can be kept in a rectangular box of dimensions 8 cm 6 cm 2 cm, is

(1) 2 cm (2) 2 cm
(3) 2 cm (4) 10 cm

Instructions for questions 18 to 19:
Answer the questions based on the information given below

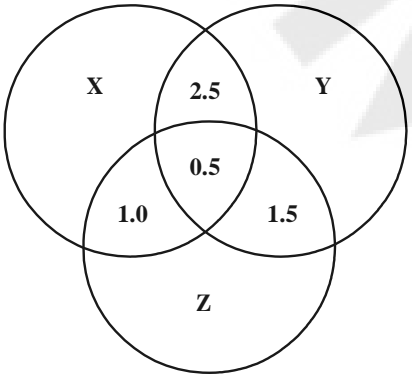

The Venn diagram given below shows the estimated readership of 3 daily newspapers (X, Y & Z) in a city. The total readership and advertising cost for each of these papers is as below

Newspapers	Readership (lakhs)	Advertising cost (Rs. per sq. cm)
X	8.7	6000
Y	9.1	6500
Z	5.6	5000

The total population of the city is estimated to be 14 million. The common readership (in lakhs) is indicated in the given Venn diagram

18. The number of people (in lakhs) who read at least one newspaper is

(1) 4.7 (2) 11.9
(3) 17.4 (4) 23.4

19. The number of people (in lakhs) who read only one newspaper is

(1) 4.7 (2) 11.9
(3) 17.4 (4) 23.4

20. Sonali invests 15% of her monthly salary in insurance policies. She spends 55% of her monthly salary in shopping and on household expenses. She saves the remaining amount of Rs. 12,750. What is Sonali's monthly income?

(1) Rs. 42,500 (2) Rs. 38,800
(3) Rs. 40,000 (4) Rs. 35,500

21. How many kgs of tea worth Rs. 25 per kg must be blended with 30 kgs of tea worth Rs. 30 per kg so that by selling the blended variety at Rs. 30 per kg there should be a gain of 10%?

(1) 36 kgs (2) 40 kgs
(3) 32 kgs (4) 42 kgs

22. In an examination, out of 80 students 85% of the girls and 70% of the boys passed. How many boys appeared in the examination if total pass percentage was 75%?

(1) 370 (2) 340
(3) 320 (4) 360

23. 300 gms of salt solution has 40% salt in it. How much salt should be added to make it 50% in the solution?

(1) 40 gms (2) 60 gms
(3) 70 gms (4) 80 gms

24.

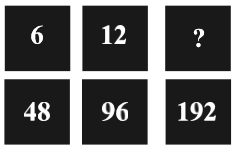

What number should replace the question mark in the image below?

(1) 18 (2) 20
(3) 22 (4) 24

25.

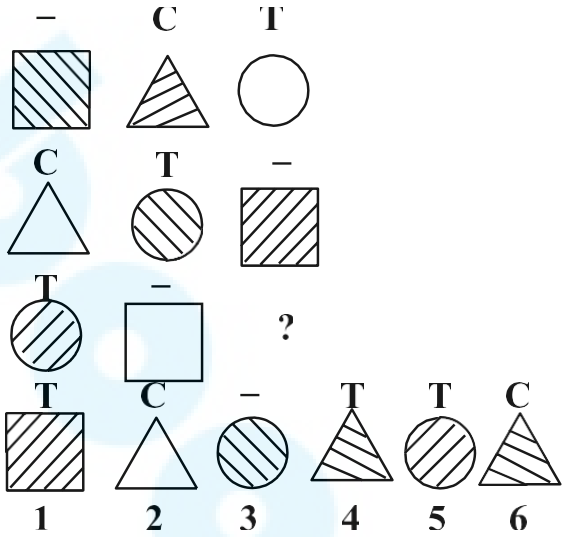

What image from bottom row should replace the question mark?

(1) 4 (2) 6
(3) 1 (4) none

26. A five-digit number divisible by 3 is to be formed using numerical 0, 1, 2, 3, 4 and 5 without repetition. The total number of ways this can be done is:

(1) 122 (2) 210
(3) 216 (4) 217

27. A contract is to be completed in 50 days and 105 men were set to work, each working 8 hours a day. After 25 days, 2/5th of the work is finished. How many additional men be employed so that the work may be completed on time, each man now working 9 hours a day?

(1) 34 (2) 36
(3) 35 (4) 37

28. A can built up a structure in 8 days and B can break it in 3 days. A has worked for 4 days and then B joined to work with A for another 2 days only. In how many days will A alone build up the remaining part of the structure?

(1) 10 days (2) 9 days
(3) 12 days (4) None of these

29. The first two terms of a geometric progression add up to 12. The sum of the third and the fourth terms is 48. If the terms of the geometric progression are alternately positive and negative, then the first term is

(1) –2 (2) –4
(3) –12 (4) 8

30. The mean of the numbers a, b, 8, 5, 10 is 6 and the variance is 6.80. Then which one of the following gives possible values of a and b?

(1) $a = 0, b = 7$ (2) $a = 5, b = 2$
(3) $a = 3, b = 4$ (4) $a = 2, b = 4$

31. An agent sells goods of value of Rs. 15,000. The commission which he receives at the ratio of 12 ½ % is

(1) Rs. 1875 (2) Rs. 2125
(3) Rs. 2000 (4) Rs. 2700

32. _____ ____ _____ _____ – equal to

(1) 0.75 (2) 0.50
(3) 0.64 (4) 0.73

Instructions for Questions 33 – 35:
The table below shows the number of people who responded to a survey about their favourite style of music. Use this information to answer the following questions to the nearest whole percentage.

Age	**15 - 20**	**21 - 30**	**31+**
Classical	6	4	17
Pop	7	5	5
Rock	6	12	14
Jazz	1	4	11
Blues	2	3	15
Hip – Hop	9	3	4
Ambient	2	2	2
	33	33	68

33. What percentage of respondents under 31 indicated that Blues is their favourite style of music?

(1) 7.1 (2) 7.6
(3) 8.3 (4) 14.1

34. What percentage of respondents aged 21-30 indicated a favourite style other than Rock music?

(1) 64% (2) 60%
(3) 75% (4) 36%

35. What percentage of the total sample indicated that Jazz is their favourite style of music?

(1) 6% (2) 8%
(3) 22% (4) 12%

Instructions for Questions 36 – 40:
The pie charts below show the percentage of students in each faculty at North West University and the number of non-US students in the Arts faculty. These percentages have been rounded to the nearest whole number. There are a total of 1049 students in Arts faculty. Use this information to answer the following questions.

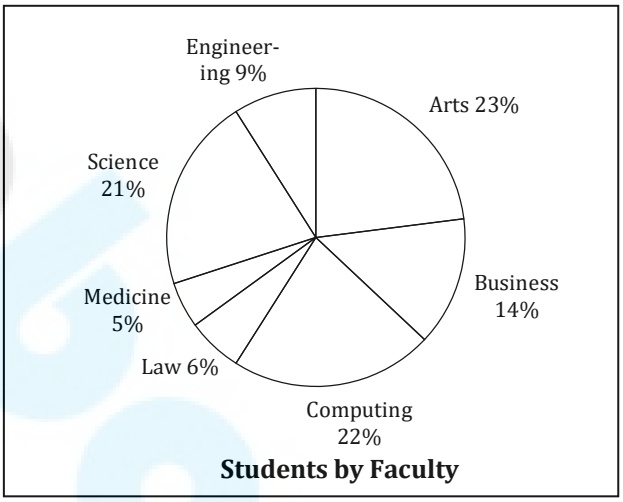

Students by Faculty

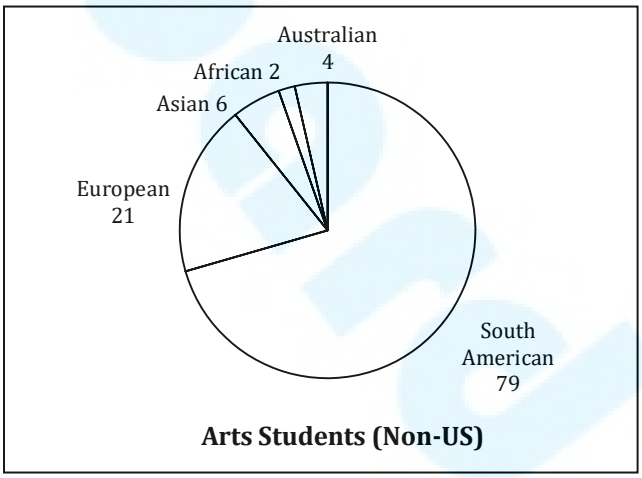

Arts Students (Non-US)

36. What percentage of students in the Arts faculty are non-US students?

(1) 14% (2) 9%
(3) 30% (4) 11%

37. How many students are there in the Engineering faculty?

(1) 420 (2) 410
(3) 390 (4) 440

38. How many students are there at the University?

(1) 4650 (2) 4560
(3) 4640 (4) 4450

39. If six percent of Science students are Asian. How many Asian students are studying Science?

(1) 48 (2) 66
(3) 120 (4) 57

40. There are 34 European medical students. What percentage of the faculty does this represent?

(1) 14% (2) 18%
(3) 16% (4) 15%

Section II

41. There are 3 societies A, B, C having some tractors each.
A gives B and C as many tractors as they already have.
After some days B gives A and C as many tractors as they have.
After some days C gives A and B as many tractors as they have.
Finally each has 24 tractors. What is the original No. of tractors each had in the beginning?

(1) A-29, B-21, C-12 (2) A-39, B-21, C-12
(3) A-21, B-12, C-29 (4) A-21, B-12, C-39

42. Although most of the fastest growing jobs in today's economy will require a college degree, many of the new jobs being created from home health aide to desktop publisher require knowledge other than gained from earning a degree. For workers in those jobs, good basic skills in reading, communication, and mathematics play an important role in getting a job and developing a career.
From the information given above it can be validly concluded that, in today's economy

(1) skills in reading, communication and mathematics play an important role in developing a career as a desktop publisher.
(2) the majority of the new jobs being created require knowledge other than that gained from earning a college degree
(3) a job as a home health aide will rely more on communication skills than on basic skills in reading and mathematics
(4) if a job is one of the fastest growing jobs, it will require a college degree.

43. According to the National Agricultural Aviation Society (NAAS), without the use of crop protection products to control insects, weeds, and diseases, crop yields per acre will drop by more than 50 percent. The first aerial application of insecticide occurred in 1921, and it was a huge success. By contrast, in today's economy all aircraft that are classified as aerial applicators do more than just apply insecticide; today, they also spread sees and apply fertilizer.
From the information given above it CANNOT be validly concluded that

(1) according to the NAAS, if crop yields per acre never drop by more than 50 percent, then crop protection products have been used to control insects, weeds, and diseases.
(2) in today's economy any aircraft that cannot be used to apply fertilizer cannot be classified as an aerial applicator
(3) in today's economy, if an aerial applicator is used, then it will be able to spread seed and to apply fertilizer
(4) according to the NAAS, if crop yields per acre drop by more than 50 percent, then crop protection products have not been used to control insects, weeds, and diseases.

44. Lou observes that if flight 409 is cancelled, then the manager could not possibly arrive in time for the meeting. But the flight was not cancelled. Therefore, Lou concludes, the manager will certainly be on time. Evelyn replies that even if Lou's premises true, his argument is fallacious. And therefore, she adds, the manager will not arrive on time after all.
Which of the following is the strongest thing that we can properly say about this discussion?

(1) Evelyn is mistaken in thinking Lou's argument to be fallacious, and so her own conclusion is unwarranted.
(2) Evelyn is right about Lou's argument, but nevertheless her own conclusion is unwarranted.
(3) Since Evelyn is right about Lou's argument, her own conclusion is well supported.
(4) Since Evelyn is mistaken about Lou's argument, her own conclusion must be false.

45. Cars are safer than planes. Fifty percent of plane accidents result in death, while only one percent of car accidents result in death.
Which of the following, if true, would most seriously weaken the argument above?

(1) Planers are inspected more often than cars.
(2) The number of car accidents is several hundred thousand times higher than the number of plane accidents.
(3) Pilots never fly under the influence of alcohol, while car drivers often do.
(4) Plane accidents are usually the fault of air traffic controllers, not pilots.

Instructions for question 46 - 48

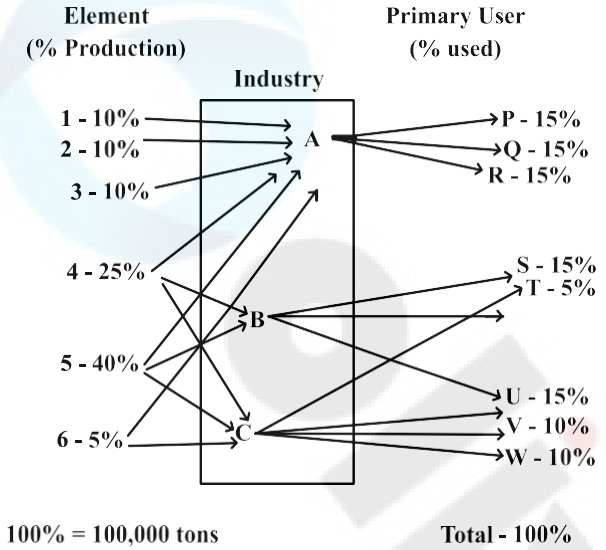

Refer to the chart below showing annual production and answer the questions that follow.

46. Which industry /industries contribute /contributes to company S?

(1) Industry A and B only (2) B and C only
(3) A and C only (4) B only

47. Industry B processes what percentage of the total production of listed elements?

(1) 25% (2) 65%
(3) 40% (4) Cannot be determined

48. Of the listed elements processed by the Industry A, how many tons are produced annually?

(1) 30,000 (2) 50,000
(3) 1,00,000 (4) 55,000

Instructions for question 49 – 52:

In each of the following questions there are two blanks marked I & II. The words to fill in these blanks are given against I as (A, B, C, D) and II as (P, Q, R, S) RESPECTIVELY.
The right words to fill in these blanks are given as four alternatives. The words on either side of the sign (::) have a similar relationship. That alternative which signifies this relationship is your answer.

49. **I** : Increase : : Descend : **II**

I. (A) Grow (B) Ascend
(C) Rise (D) Price
II. (P) Reduce (Q) Down
(R) Decrease (S) Mountain

(1) AR (2) RB
(3) CP (4) DQ

50. Modern : **I** : : **II** : Old

I. (A) Ancient (B) Death
(C) Famous (D) Civilization
II. (P) Industrialisation (Q) Young
(R) Fashion (S) Western

(1) AQ (2) AS
(3) BP (4) CR

51. Part : **I** : : Class : **II**

I. (A) Section (B) Whole
(C) School (D) Students
II. (P) Student (Q) School
(R) Teachers (S) Room

(1) AR (2) BQ
(3) CP (4) DS

52. Summit : Apex :: **I** : **II**

I. (A) beautiful (B) Picture
(C) Attractive (D) Enhancing
II. (P) Comfortable (Q) Pretty
(R) Healthy (S) Brave

(1) AQ (2) BP
(3) DS (4) CR

53. If in a certain code BEAUTIFUL is coded as 573041208, BUTTER as 504479, how is FUTURE coded in that code?

(1) 201497 (2) 204097
(3) 704092 (4) 204079

54. How many Mondays are there in particular month of a particular year if the month ends on Wednesday?

(1) 4 (2) 5
(3) 3 (4) Cannot be specified

Instructions for question 55 – 56:

There are two rows of numbers in each question. The upper row is complete and in the lower row one number is missing. Find a suitable number to fill the blank space so that the symmetry with the upper row is maintained.

55.

17	102	12
15	?	10

(1) 211 (2) 75
(3) 125 (4) 117

56.

12	336	14
15	?	16

(1) 220 (2) 480
(3) 125 (4) 450

Instructions for question 57 - 58

Seven People A, B, C, D, E, F, G are planning to enjoy boating. There are only two boats, and the following conditions are to be kept in mind.

(I) A will go in the same boat in which E is to go.
(II) F cannot go in the same boat in which C is, unless D is also accompanying.
(III) Neither B nor C can be given the boat in which G is.
(IV) The maximum number of persons in one boat can be four only.

57. If F and B are in one boat, which of the following statements is true?

(1) G is in the other boat
(2) D is in the other boat
(3) C is in the other boat
(4) E is with F and B in one boat

58. If E gets the boat with F, which of the following is the complete and accurate list of the people who must be sitting in other boat?

(1) F and E (2) G and A
(3) D and A (4) C, D and B

Instructions for question 59 - 60

A series of figures has been shown on the left. Find the figure in the place of **?** from the figures on the right.

59.

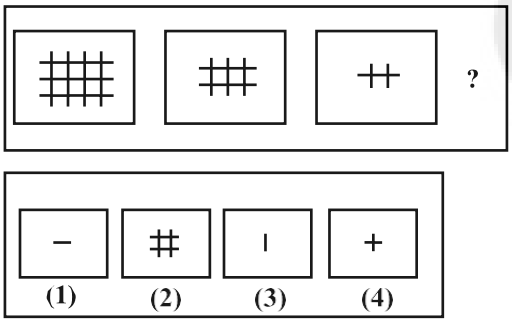

60.

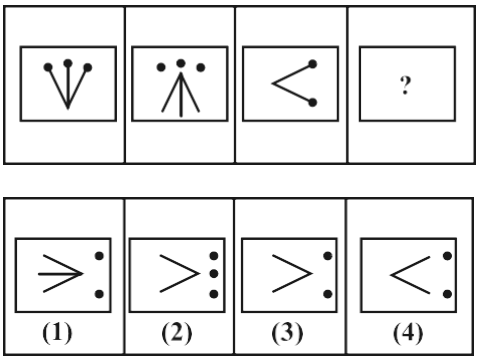

61. Complete the following series.
(GMSY, IOVA, KQWC, ?)

(1) MSYE (2) NSYE
(3) MYTE (4) MSYF

Instructions for question 62 – 65:

Following is a new plan called 'Airtel One', introduced by Airtel (GSM service Provider) for its post-paid customers.

Pulse Rate	60 Secs		
Price of Plan	Rs. 99		
Free Airtime on Plan	Nil		
Incoming Calls (Rs.)	Free		
Outgoing Calls (Rs./minute)	Airtel	GSM/CDMA (10 Digit)	Landline/WLL
LOCAL RATES	Rs. 1	Rs. 1	Rs. 2
STD RATES			
50-200 KM	Rs. 1.50	Rs. 1.50	Rs. 2
200-500 KM	Rs. 1.50	Rs. 2.50	Rs. 2.50
500+ KM	Rs. 1.50	Rs. 3.00	Rs. 3.50
ISD			
USA, Canada, Europe(Fixed Line)	Rs. 7		
Gulf, Europe(Mobile)SAARC	Rs. 10		
Rest of the world	Rs. 40		
SMS			
Local	Rs. 1.50		
National	Rs. 2.00		
International	Rs. 5.00		
Value Added Service(Rs.)	Rs. 3.00 and Rs. 6.00 Depending on the service		
Monthly bill = Call charges + SMS charges + Price of Plan			

62. If Mohan made STD calls (within 100 kms) for 30 min and spent 100 min on local calls with 30% on landline, 40% in GSM and 30% on Airtel, and Rohan spent 18 min on STD within 150 Kms and spent 120 mins on local calls with 30%, 40% and 30% on GSM, landline and Airtel respectively, then who spent more?

(1) Mohan
(2) Rohan
(3) Both spent the same amount.
(4) Cannot be determined.

63. A new SMS scheme was introduced @60p/local SMS, with an additional monthly charge of Rs. 35. Who will not benefit from the scheme? A Person sending

(1) 38 local SMS a month
(2) 40 local SMS a month
(3) 60 local SMS a month
(4) 59 local SMS a month

64. A bill of Rs 199/Month is definitely not possible when you make only

(1) 30 calls to Airtel on STD (500+Kms) and 55 local calls in a month
(2) 16 calls to Airtel on STD (15 Kms and 76 local calls in a month)
(3) 10 STD calls (250 Kms) each to Airtel, GSM and landline respectively and 30 locals in a month
(4) 8, 4 and 7 calls to Airtel, GSM and landline respectively on STD (500+Kms) and 55 local calls in a month

65. A person makes 12 minutes of ISD calls in a month. If 80% of his ISD bill came from calling the rest of the world, then the ISD calls for the minimum duration were made to which of the following group of countries?

(1) USA, Canada, Europe (Fixed Line)
(2) Gulf, Europe (Mobile), SAARC
(3) Rest of the world
(4) Cannot be determined.

Instructions for question 66 – 67:

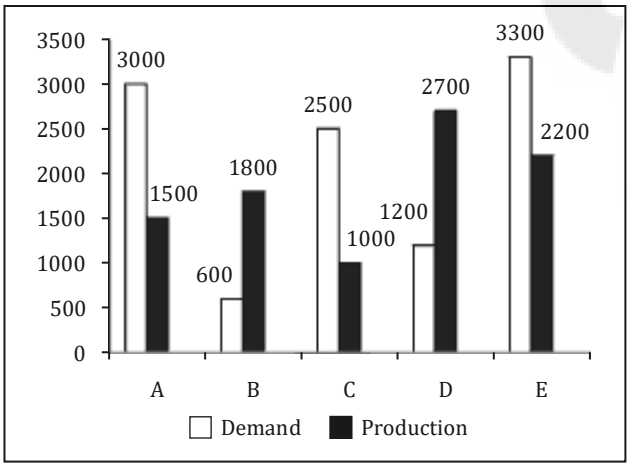

These questions are based on the graph which shows the demand and production statistics of 5 T.V. companies

66. What is the difference between the average demand and the average production of the five companies taken together?

(1) 1400 (2) 400
(3) 280 (4) 138

67. The production of the company D is how many times of the production of the company A?

(1) 1.8 (2) 1.5
(3) 2.5 (4) 1.11

Instructions for question 68 – 69:

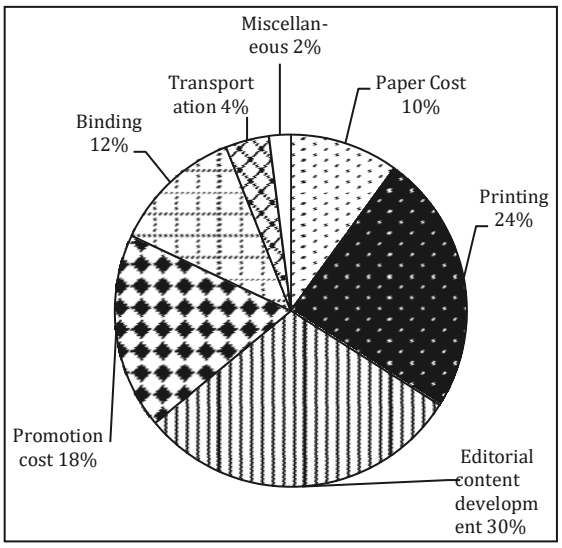

The following questions are based on the pie-chart given below which gives the expenditure incurred in printing a magazine:

68. What is the angle for the sector representing paper cost?

(1) 10 degrees (2) 36 degrees
(3) 23.5 degrees (4) 45 degrees

69. For a given issue of the magazine, the 2% of the cost is Rs. 2,000 and the print-run is 12,500 copies. What should be the sale price if the publisher desires a profit of 5 percent?

(1) Rs.5 (2) Rs.7.5
(3) Rs.8 (4) Rs.8.40

70. If 'water' is called 'food', 'food' is called 'tree' , 'tree' is called 'sky' , 'sky' is called 'wall' , on which of the following does a 'fruit' grow?

(1) Water (2) Food
(3) Tree (4) Sky

Section III

Instructions for question 71 & 72
Choose the correct option to fill the blank for correct grammatical use.

71. She is a close friend of_____.

(1) my (2) I
(3) me (4) mine

72. He took care of her_____she was restored to health.
(1) when (2) before
(3) after (4) till

73. Choose the correct option: The man_____his appearance completely since then.

(1) is changing (2) changed
(3) has changed (4) is changed

74. From the options below, choose the word with the incorrect spelling:

(1) Diarrhea (2) Diaper
(3) Dichotomy (4) Dias

75. Choose the word spelt correctly :

(1) superintendant (2) sieve
(3) alloted (4) dissipate

Instructions for question 76 – 79
Fill in the blanks with the correct pair of words:

76. He lives____Bangaluru____115, Richmond Road.

(1) at in (2) in at
(3) at on (4) in on

77. 'Aurally challenged' is a_____for the_____.

(1) metaphor blind (2) euphemism deaf
(3) simile disabled (4) synonym dumb

78. If error is a_____, fault is_____.

(1) defect - a mistake (2) mistake - a defect
(3) slip - an inaccuracy (4) blunder - to blame

79. The man has_____the rules of ethical conduct; he is _____a beast.

(1) flaunted - literally (2) ignored - basically
(3) broken - as (4) flouted - virtually

Instructions for question 80 – 81
Which punctuation mark is missing in the following sentences?

(1) inverted commas (2) semicolon
(3) comma (4) hyphen

80. Part of Australia is known to the natives as The Outback.

81. I know that you want to learn to drive Rima but you are too young.

Instructions for question 82 – 83
Select as option the word closest in meaning to the given word:

82. Veracious

(1) False (2) Varied
(3) Image (4) Truthful

83. Perturb

(1) Stipulate (2) Turn around
(3) Disturb greatly (4) Compatible

Instructions for question 84 – 85
Choose the option that is the closest in meaning to the phrases in bold:

84. He was a king who ruled his subjects **with a high hand.**

(1) sympathetically (2) oppressively
(3) democratically (4) generously

85. **I racked my brains** to solve this difficult problem.

(1) I read a large number of books.
(2) I consulted several people.
(3) I used my commonsense.
(4) I subjected my mind to hard thinking.

Instructions for question 86 – 87
Select the most appropriate meaning of the underlined idiomatic phrase:

86. I was supposed to give a speech to my English class, but **I got cold feet** and I didn't go.

(1) My English class-room makes my feet feel too cold.
(2) My feet got cold so I didn't go.
(3) I got too nervous and I didn't go.
(4) It was winter time and I had no socks for my feet.

87. Take care of what u say! **You will have to eat your words!**

(1) You have no food to eat.
(2) You will have to take back what you have said.
(3) You are not good with your language.
(4) None of the above.

88. Which two sentences convey the same idea?

1) Shouldn't they have checked your tickets?
2) I wonder if they should have checked your tickets.
3) I want to know if they checked your tickets.
4) They should have checked your tickets.

(1) 2, 3 (2) 1, 2
(3) 1, 4 (4) 2, 4

Instructions for question 89 – 90
Choose a single word which is opposed to the meaning contained in the sentence.

89. He was magnanimous and his benevolence made him give to charity.

(1) mean (2) cruel
(3) snobbish (4) tyrannical

90. Biannual is

(1) once in two years (2) every year
(3) twice a year (4) after every two years

91. Choose the odd one out :

(1) temporal (2) ephemeral
(3) transient (4) eternal

92. Choose the correct option :
If ' inter' means between as in interstate , 'intra' as in intravenous means_____.

(1) into (2) onto
(3) within (4) without

93. Match the part of speech (in bold) to their usage(**down**)

1. Adjective 5. The fire engine came rushing **down** the hill.
2. Preposition 6. He has seen the ups and **downs** of life.
3. Noun 7. **Down** with the tyrant!
4. Verb 8. The porter was hit by the **down** train.

(1) 1-8, 2-5, 3-6, 4-7 (2) 1-6, 2-5, 3-8, 4-7
(3) 1-5, 2-6, 3-7, 4-8 (4) 1-5, 2-7, 3-6, 4-8

Instructions for question 94
Match the items in the column I with those in column II. Choose the correct answer combination given below.

94.

I	II
1. As deaf as	5. gall
2. As bitter as	6. an eel
3. As unpredictable as	7. a post
4. As slippery as	8. the weather

a	b	c	d
1 - 7	1 - 7	1 - 8	1 - 5
2 - 6	2 - 5	2 - 6	2 - 7
3 - 8	3 - 8	3 - 5	3 - 6
4 - 5	4 - 6	4 - 7	4 - 8

Instructions for question 95
Match the part of speech (in bold) to their usage.

95. ABOVE

1. adjective 5. Rain comes from **above**.
2. adverb 6. His conduct is **above** suspicious.
3. Noun 7. Look **above** the mantel piece.
4. preposition 8. The **above** information is for the public.

a	b	c	d
1 - 8	1 - 7	1 - 8	1 - 6
2 - 7	2 - 6	2 - 5	2 - 8
3 - 5	3 - 5	3 - 6	3 - 5
4 - 6	4 - 8	4 - 7	4 - 7

Instructions for question 96 - 97
Choose the segment with the error. If there is no error, choose 4

96. Idli and Sambar make the breakfast in the South.
1 2 3 4

97. Your account should have been credited
1 2
with three months' interest.
3 4

98. Choose the sentence where the underlined word is used appropriately.

1. Who's car are you planning to borrow?
2. Whose planning to have a birthday party?
3. He is the person who you met at the junction.
4. Does he know whom to about the hotel reservations?

Instructions for question 99 - 100
Choose
1 if the first sentence is correct
2 if the second sentence is correct
3 if both sentences are correct
4 if both sentences are wrong.

99.

1. Can you imagine his forgetting his own birthday?
2. Can you imagine him forgetting his own birthday?

1 2 3 4

100.

1. Recently I read about a unique wedding that took place in the newspaper.
2. Recently I read in the newspaper about a unique wedding that took place.

1 2 3 4

101. Complete the given sentence by choosing the correct phrase.

You cannot succeed unless
(1) you do not work hard.
(2) you shall not work hard.
(3) you will work hard.
(4) you work hard.

102. Re-arrange the scrambled segments in logical order to make a complete sentence.

1. to place where more opportunities are available
2. and so there is a great demand for English
3. for professional and economic growth
4. because it takes one outside one's own community
5. English is language of opportunities

(1) 1, 2, 5, 3, 4 (2) 5, 4, 1, 3, 2
(3) 3, 1, 4, 2, 5 (4) 2, 1, 3, 5, 4

103. Choose the best construction:

(1) If you would have taken care you wouldn't have got typhoid.
(2) If you took care you wouldn't have got typhoid.
(3) If you take care you wouldn't have got typhoid.
(4) If you had taken care you wouldn't have got typhoid.

Instructions for question 104 - 105
Choose the correct option**.**

104. At times, we are all_____to be mistaken.

(1) apt (2) likely
(3) considered (4) able

105. He hardly cares,_____?

(1) does he (2) doesn't he
(3) will he (4) won't he

Instructions for question 106 - 107
Identify the figures of speech in the following sentences**:**

106. As proud as a peacock.

(1) Metaphor (2) Simile
(3) Apostrophe (4) Epigram

107. Death lays his icy hand on kings.

(1) Personification (2) Exclamation
(3) Simile (4) Anticlimax

Instructions for question 108 - 110
Read the passage carefully and answer within the context.

"A way to deal with frozen feelings"

Every child experiences all that happens around him with total awareness. In the first seven years the child's brain is like a sponge, taking in all sensory inputs and building his idea of his surroundings. As long as the environment is safe, the child learns with incredible speed. However, when the environment is scary or stressful, the child unlearns past learning just as rapidly.

In the early years of every child's life, whenever there is shock, violence, fear or pain, these intense emotions are imprinted deeply into memory. Whenever the same activity or situation is repeated, the nervous system and body subconsciously re-experience the memory of that trauma.

Any emotional situation that takes us out of the present and into the past means that whenever the same kind of emotion crops up later in our life we return to the past for our reference point. If that point was at age three, we find ourselves behaving like a three-year-old. We feel childish and we behave childishly. Our feelings are the cause of this 'glitch' in our learning process. We know we should be able to make a positive change, but that doesn't change anything.

The process of change need not be traumatic. We couldn't have done any better because we didn't know how to. But we should realise that was then and this is now! We can choose to choose again. It's up to us. It's our movie!

108. The "Frozen Feelings" being talked about are about

(1) negative childhood experiences
(2) childhood learning patterns
(3) inability to learn as an adult
(4) none of the above.

109. A 'glitch' is

(1) a ditch
(2) uneasy emotions
(3) sudden malfunction or breakdown
(4) learning patterns

110. Identify the correct sentence, based on the paragraph

(1) The process of change needs to be traumatic.
(2) We feel childish and we behave childishly.
(3) Both sentences are incorrect.
(4) Both the sentences are correct.

Section II

111. Dendrochronology is

(1) The method of scientific dating based on the analysis of tree-ring growth patterns.
(2) A core sample from the accumulation of snow and ice over many years that have re-crystallized and have trapped air bubbles from previous time periods.
(3) is the study of glaciers or more generally ice and natural phenomena that involve ice.
(4) The scientific study of landforms and the processes that shape them.

112. Which company launched the first mobile phone operation in India?

(1) Bharti Airtel (2) Essar
(3) Max Touch (4) Modi Telstra

113. Which is the longest running English language TV cartoon in history, first launched by Warner Brothers in 1969 exclusively for television, and is now popular fare on the Cartoon Network?

(1) Scooby Doo (2) Tom and Jerry
(3) Popeye (4) Johnny Bravo

114. The expansion for BIFR, in the context of the Indian Industry is:

(1) Board for Industrial and Financial Reconstruction
(2) Bureau for Industrial and Financial Reconstruction
(3) Board for Investment and Financial Reconstruction
(4) Bureau for Investment and Financial Reconstruction

115. What is Ekistics?

(1) The water sports related study
(2) The science of Body Mass
(3) The art of card tricks
(4) The science of human settlements

116. What is Red Herring in an IPO?

(1) Prospectus
(2) Submission of Form
(3) Funds Generated during IPO
(4) Minimum Offer per Share

117. Eight O'clock Coffee, a US based coffee marketer, is a group company of

(1) Tata (2) ITC
(3) Britannia (4) Unilever

118. Bio-diesel is extracted from the following plant:

(1) Hibiscus (2) Aloe Vera
(3) Jatropha (4) Chamomile

119. Which woman tennis player won the maximum number of Grand Slam singles titles in the history of tennis?

(1) Steffi Graf (2) Martina Navratilova
(3) Billi Jean King (4) Margaret Court

120. What is the nickname of New York city?

(1) Big Sweet Lime (2) Big Apple
(3) Big Grape (4) None of the above

121. Which was the first Indian company to be listed in NASDAQ?

(1) TCS (2) Wipro
(3) Infosys (4) Cognizant

122. "TAREGNA" – a village in Bihar was in the news because of

(1) Rahul Gandhi's election campaign
(2) Viewing of the solar eclipse
(3) A visit by Hillary Clinton
(4) The Naxal massacre of tribals

123. The driver for Formula One's Force India Team is

(1) Mark Webber (2) Adrian Sutil
(3) Felipe Massa (4) Jensen Button

124. (MDRT) – Million Dollar Round Table consists of

(1) World's richest industrialists
(2) World's most powerful golfers
(3) Global Association of Life Insurance professionals
(4) World's richest sports persons

125. Who declares the "Credit Policy" of India?

(1) The Finance Ministry
(2) Reserve Bank of India
(3) The Commerce Ministry
(4) The Indian Bank's Association

126. Name of the body which regulates the stock Exchanges in India is

(1) CBI (2) CID
(3) SHCIL (4) SEBI

127. Rafflesia arnoldii is its botanical name and it holds a world record in the plant world. What's the record?

(1) Tallest cacti (2) Largest bloom
(3) Longest surviving tree (4) Smallest plant

128. Temujin was a famous historical character of the world, but we know him by a different name.
Which one?

(1) Babur (2) Genghis Khan

(3) Kublai Khan (4) Emperor Nero

129. What is Short Selling in stock market lingo?

(1) Selling the shares which you do not own.
(2) Selling a share after owning it for a short period of time.
(3) Selling all the shares in your booty which are not productive.
(4) Selling of shares which are quoted for a short period of time.

130. Mahatma Gandhi was nominated for the Nobel Peace prize for the first time in the year 1937 and last time in the year 1948. How many times in between these two years was he nominated?

(1) 1 (2) 3 (3) 2 (4) 0

131. Which organization instituted the Nobel Prize in Economics?

(1) Svenska Handelsbanken
(2) International Monetary Fund
(3) Economics Department of Oxford University
(4) Sveriges Riksbank

132. Film stars have been endorsing Lux beauty soap since ages. Who was the first actress of Bollywood to do so?

(1) Madhubala (2) Leela Naidu
(3) Suraiya (4) Leela Chitnis

133. India's interstate cricket tournament is named after Kumar Shri Ranjitsinghji Vibhaji Jadeja or in short Ranji, the great cricket legend. He played his cricket in England and also played for English national team. Which county he used to play for in the league cricket of England?

(1) Sussex (2) Essex
(3) Somerset (4) Surrey

134. As a practice, all major states' capitals have offices of Reserve Bank of India with only one exception. Which city of India has an office of RBI without being a state capital?

(1) Pune (2) Allahabad
(3) Baroda (4) Nagpur

135. This distinguished Indian was born on 28th December 1937 in Surat. He has completed the Advanced Management Program at Harvard Business School, USA. He turned down a job offer from IBM to join his family business and today he is one the top business leaders of India. Name the tycoon.

(1) Ratan Tata (2) Anil Ambani
(3) Azim Premji (4) Anand Mahindra

136. It's known to be used in Egypt in 3000 BC, but its name had been derived from an old French expression. It is made from the fermentation of ethanol in a process that yields its key ingredient, ethanoic acid. What is it?

(1) Tabasco Sauce (2) Phenol
(3) Vinegar (4) Soya Sauce

137. The name of this Japanese company literally means "three diamonds". Which one?

(1) Sanyo (2) Mutsuhito
(3) Mitsubishi (4) Suzuki

138. Who were the first twins to play test cricket?

(1) Merv and Kim Hughes
(2) Ian and Greg Chappell
(3) Surinder and Mohinder Amarnath
(4) Steve and Mark Waugh

139. Which country has the largest rail network in the world?

(1) India (2) China
(3) U.S.A (4) U.K.

140. Who won the 2009 French open tennis ladies title?

(1) Svetlana Kuznetsova
(2) Kristina Mladenovic
(3) Maria Sharapova
(4) Venus Williams

141. Who invented the microchip?

(1) Robert Noyce and Jack Kilby
(2) Larry Page and Sergey Brin
(3) Sabeer Bhatia
(4) Gordon Moore & Robert Noyce

142. Which is the largest landlocked country in the world?

(1) Switzerland (2) China
(3) Kazakhstan (4) Mongolia

143. Which country makes Panama hats?

(1) Ecuador (2) Panama
(3) Cuba (4) Bolivia

144. Who was the Prime Minister of India when the 42nd Amendment Bill bringing in the changes in the Constitution was passed?

(1) Rajiv Gandhi (2) V.P. Singh
(3) Indira Gandhi (4) Morarji Desai

145. Which one of the following planets lost its planet status recently?

(1) Moon (2) Neptune
(3) Pluto (4) Saturn

146. One barrel of oil is approximately equivalent to how many litres?

(1) 200 (2) 150
(3) 120 (4) 160

147. Five year plans in India are finally approved by the :

(1) Union Cabinet
(2) President on the advice of prime minister
(3) National Development Council
(4) Planning commission

148. Many a time we read in the newspapers about Southern Cone of South America which includes Argentina, Chile, Paraguay, Uruguay and Peru. Which is the most spoken language of this geographical area?

(1) Portuguese (2) Spanish
(3) French (4) English

149. Which one of the following is not a member of the organization of petroleum exporting countries (OPEC)?

(1) Algeria (2) Brazil
(3) Ecuador (4) Nigeria

150. Who invented the 'computer laptop'?

(1) Arthur Wynna – USA
(2) Q. Daimler – Germany
(3) Sinclair - Britain
(4) None of the above